Berechne die Zwillingaufgaben bis 10

Zwillinge

1.

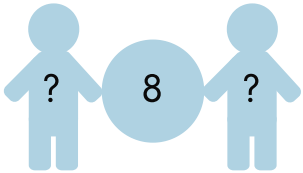

4 2 3 5

2.

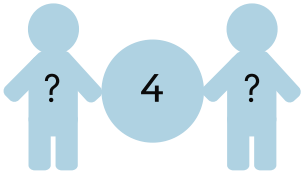

4 3 1 2

3.

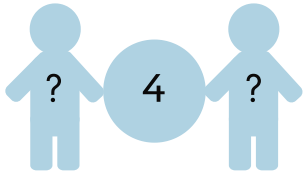

4 5 2 1

4.

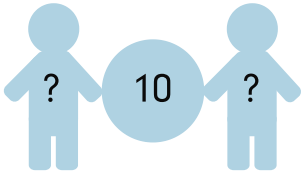

5 2 3 4

5.

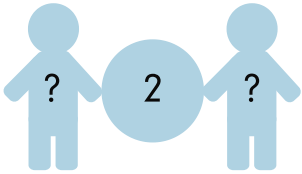

3 1 4 5

6.

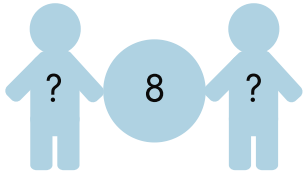

1 3 5 4

7.

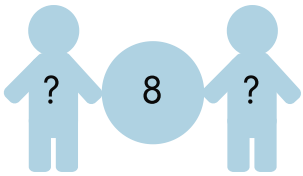

4 1 2 5

8.

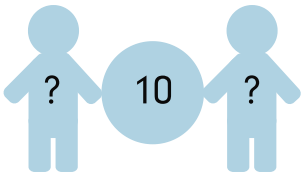

3 1 2 5

9.

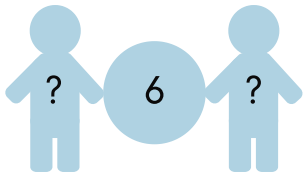

1 4 3 2

10.

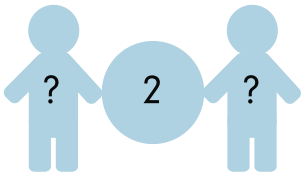

1 2 5 4

11.

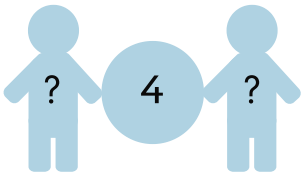

1 5 2 4

12.

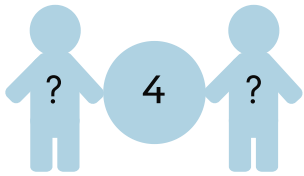

5 2 1 4

Berechne die Zwillingaufgaben bis 10 | ANTWORTEN

Zwillinge

1.

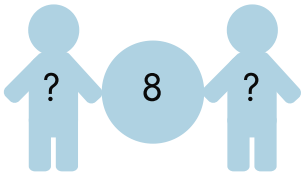

4 2 3 5

2.

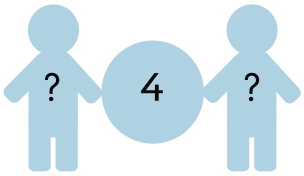

4 3 1 **2**

3.

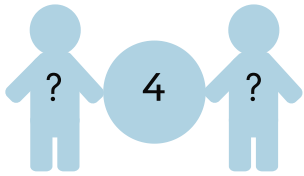

4 5 **2** 1

4.

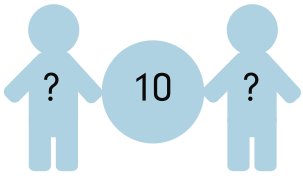

5 2 3 4

5.

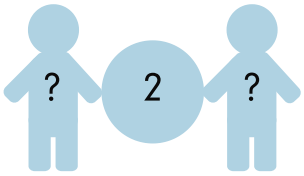

3 **1** 4 5

6.

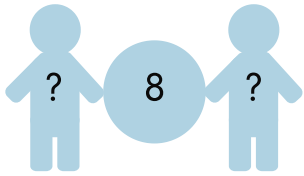

1 3 5 **4**

7.

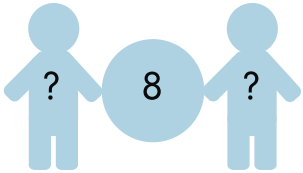

4 1 2 5

8.

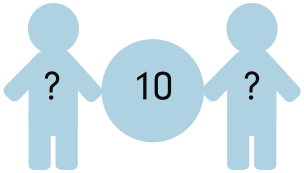

3 1 2 **5**

9.

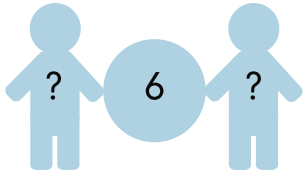

1 4 **3** 2

10.

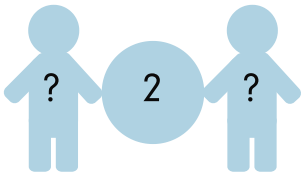

1 2 5 4

11.

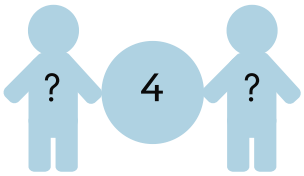

1 5 **2** 4

12.

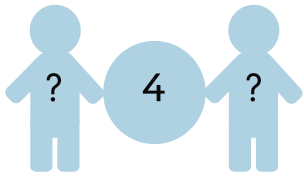

5 **2** 1 4