Welche Zahl gehört auf das Blatt?

Rechenblumen

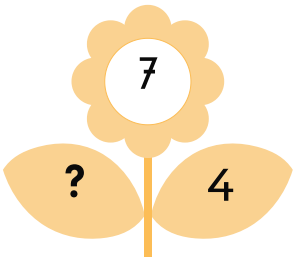

3 4 6 5

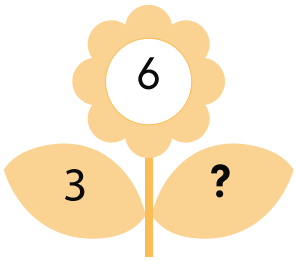

4 6 3 5

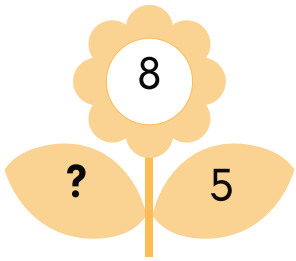

6 3 5 4

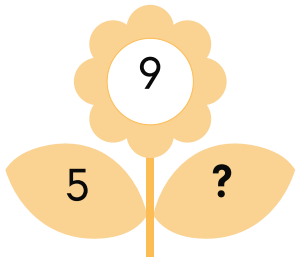

7 4 6 5

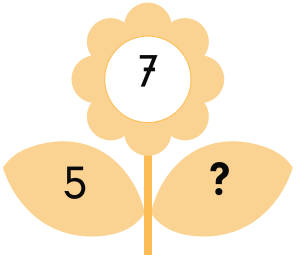

5 2 4 3

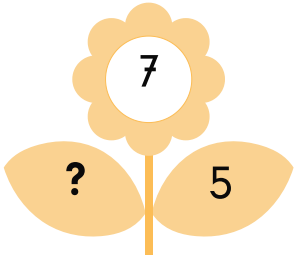

2 4 3 5

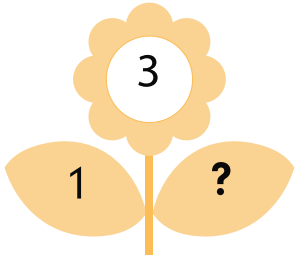

3 2 4 5

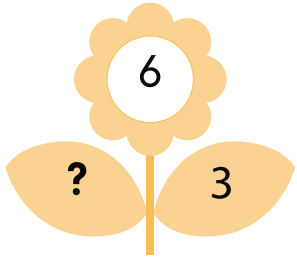

6 4 3 5

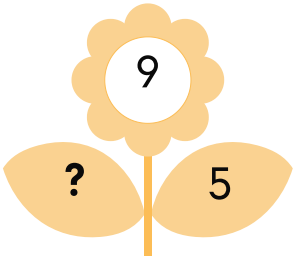

5 4 6 7

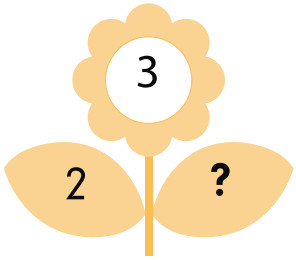

1 3 4 2

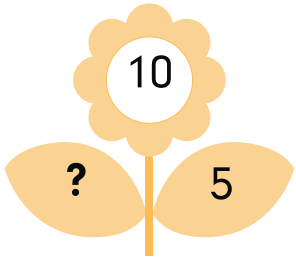

5 8 7 6

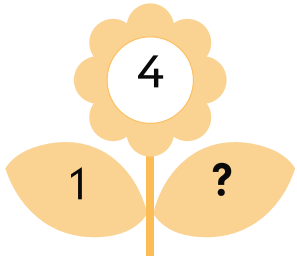

6 3 5 4

Welche Zahl gehört auf das Blatt? | ANTWORTEN

Rechenblumen

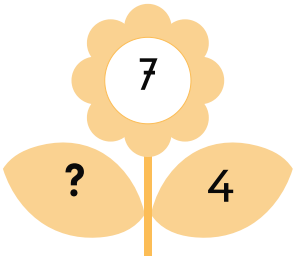

3 4 6 5

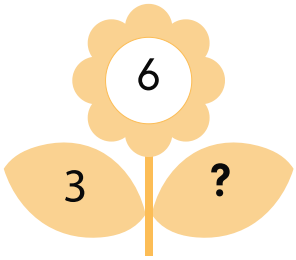

4 6 3 5

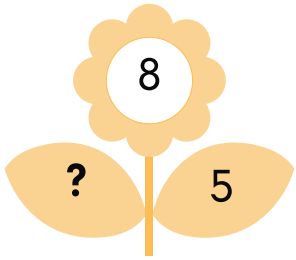

6 3 5 4

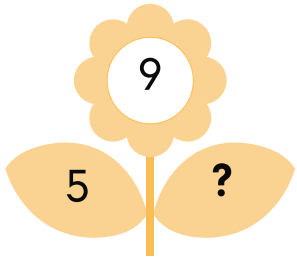

7 4 6 5

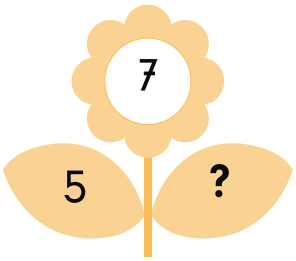

5 2 4 3

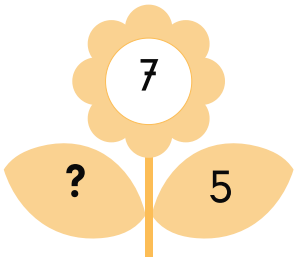

2 4 3 5

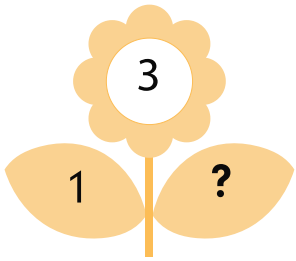

3 2 4 5

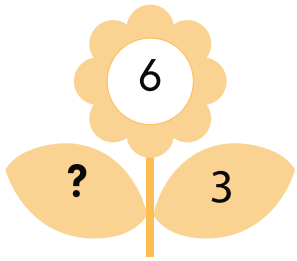

6 4 3 5

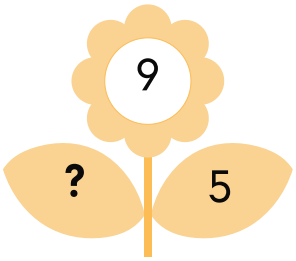

5 4 6 7

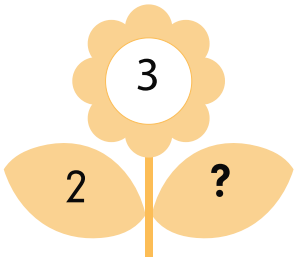

1 3 4 2

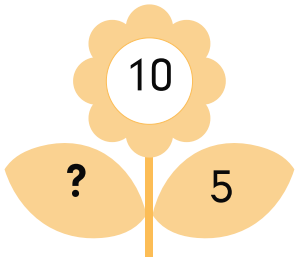

5 8 7 6

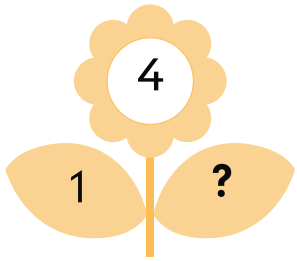

6 3 5 4