Welche Zahl gehört auf das Blatt?

Rechenblumen

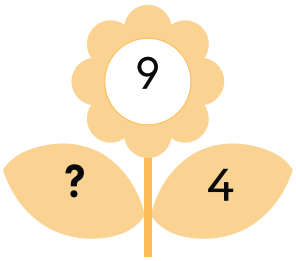

7 8 5 6

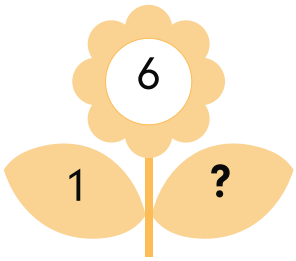

8 7 6 5

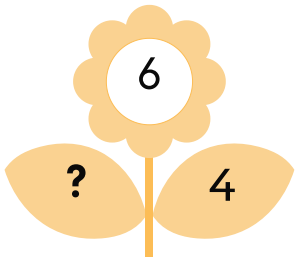

2 5 4 3

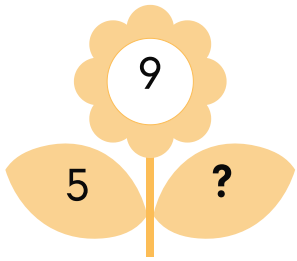

4 5 6 7

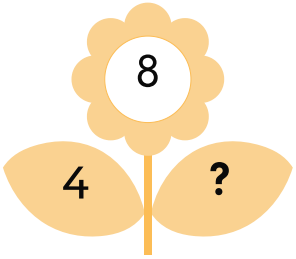

6 4 7 5

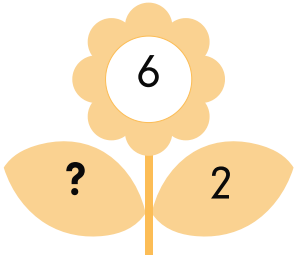

7 6 4 5

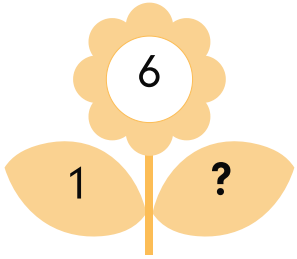

8 7 6 5

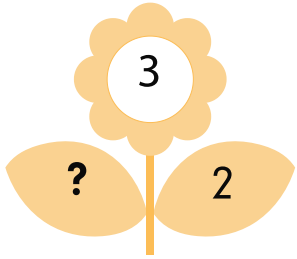

2 4 3 1

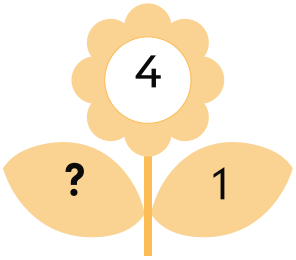

4 6 3 5

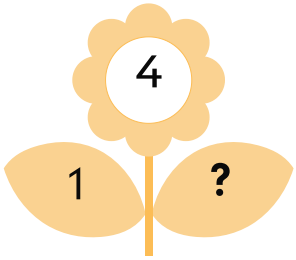

6 3 5 4

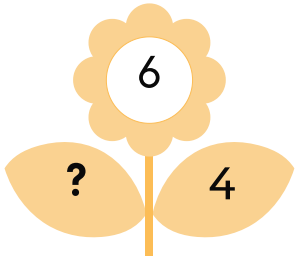

2 4 5 3

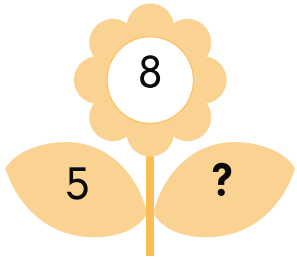

3 4 5 6

Welche Zahl gehört auf das Blatt? | ANTWORTEN

Rechenblumen

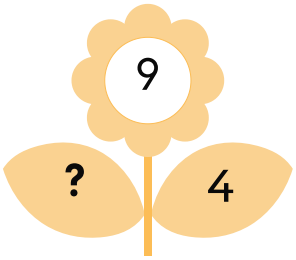

7 8 **5** 6

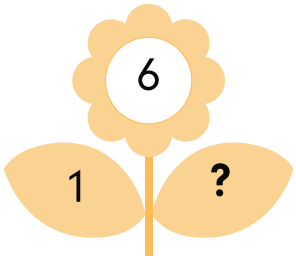

8 7 6 **5**

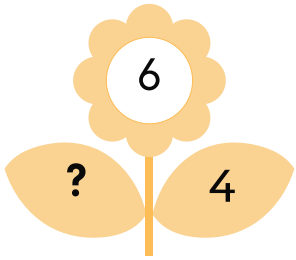

2 5 4 3

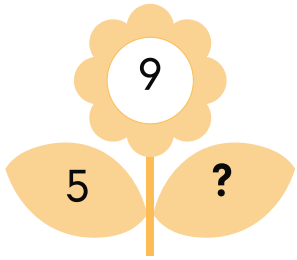

4 5 6 7

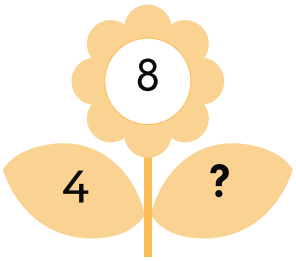

6 **4** 7 5

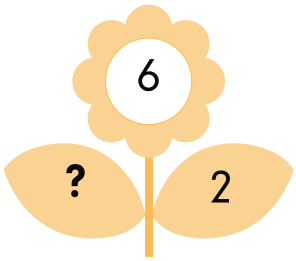

7 6 **4** 5

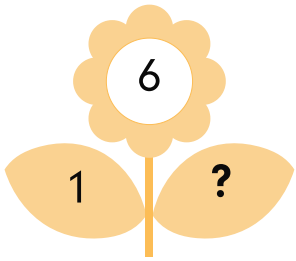

8 7 6 **5**

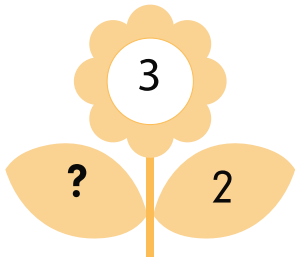

2 4 3 **1**

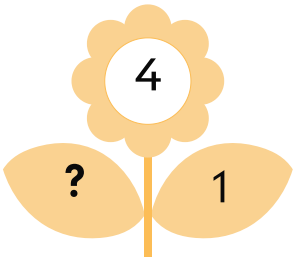

4 6 **3** 5

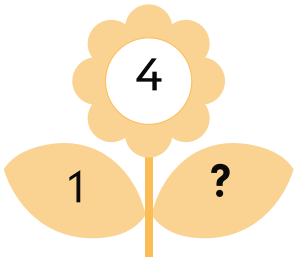

6 **3** 5 4

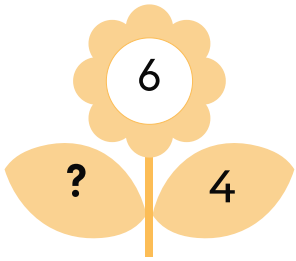

2 4 5 3

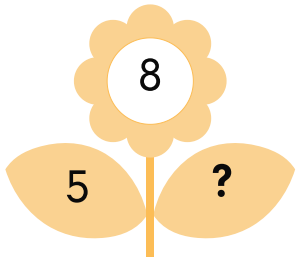

3 4 5 6