Welche Zahl gehört auf das Blatt?

Rechenblumen

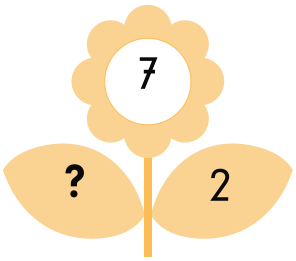

8 6 5 7

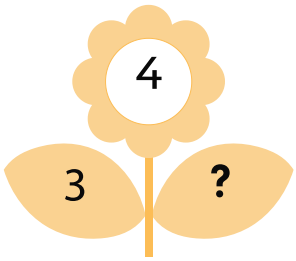

2 3 1 4

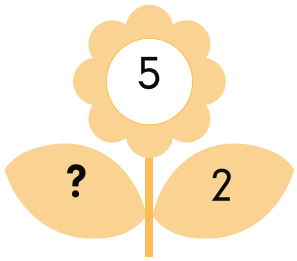

3 5 4 6

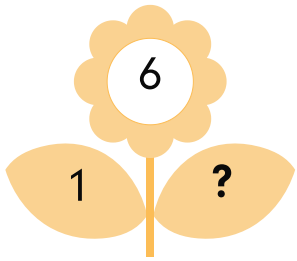

8 5 6 7

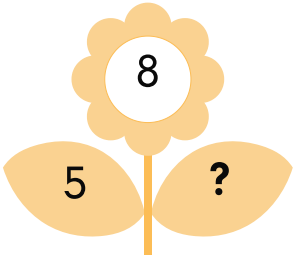

5 4 3 6

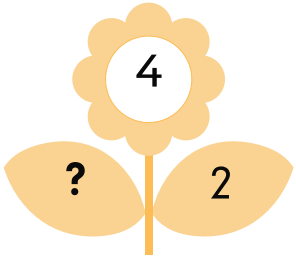

5 2 4 3

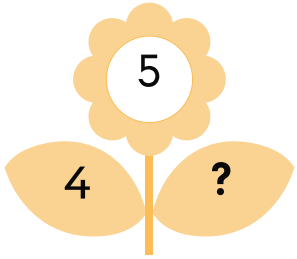

1 4 3 2

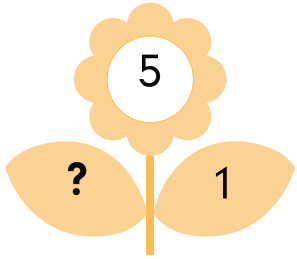

5 4 7 6

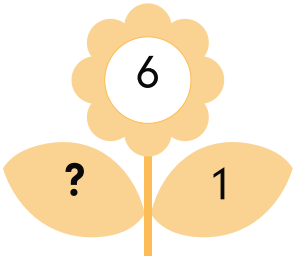

8 6 7 5

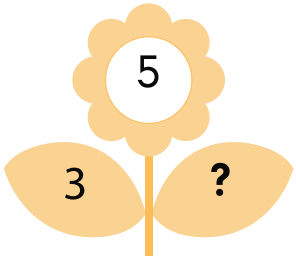

5 4 3 2

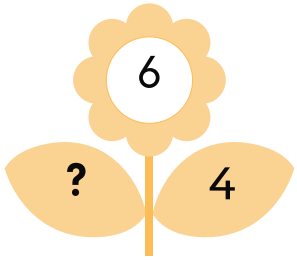

5 2 3 4

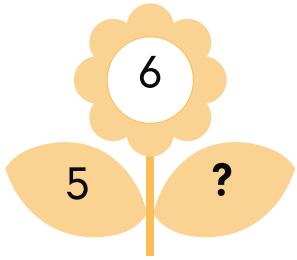

3 4 2 1

Welche Zahl gehört auf das Blatt? | ANTWORTEN

Rechenblumen

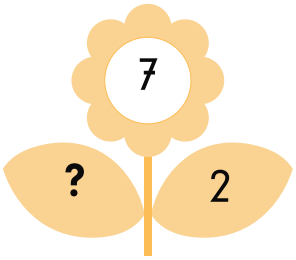

8 6 **5** 7

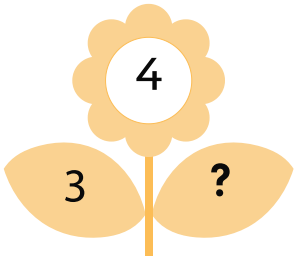

2 3 **1** 4

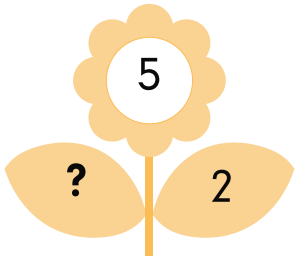

3 5 4 6

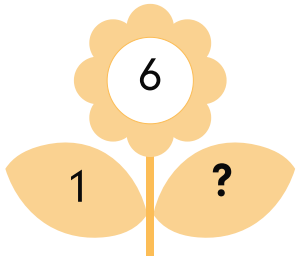

8 **5** 6 7

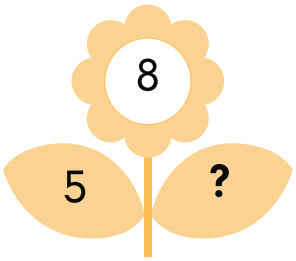

5 4 **3** 6

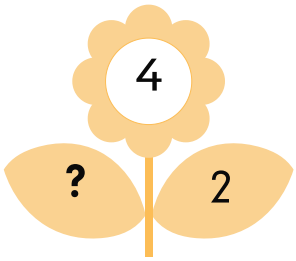

5 **2** 4 3

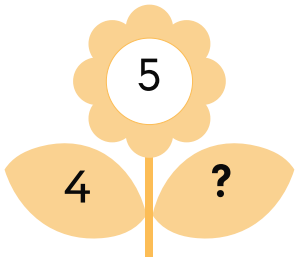

1 4 3 2

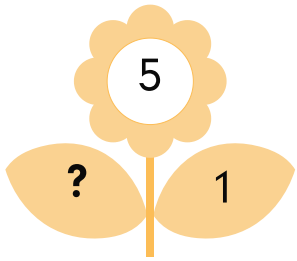

5 **4** 7 6

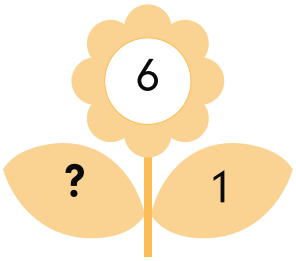

8 6 7 **5**

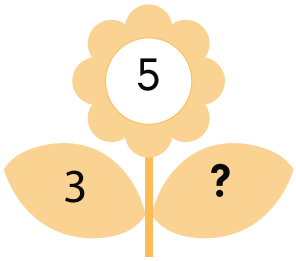

5 4 3 **2**

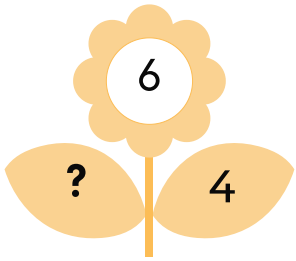

5 **2** 3 4

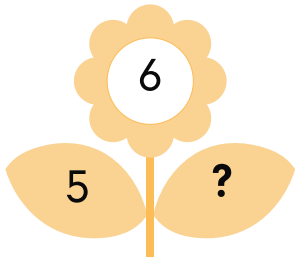

3 4 2 **1**