Welche Zahl gehört auf das Blatt?

Rechenblumen

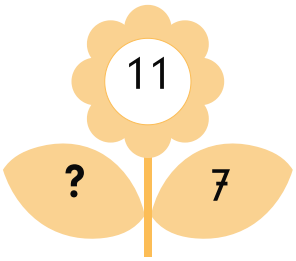

6 4 5 7

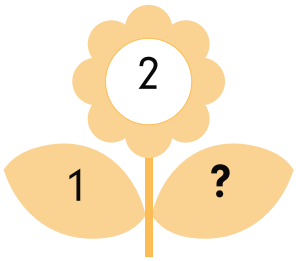

2 1 3 4

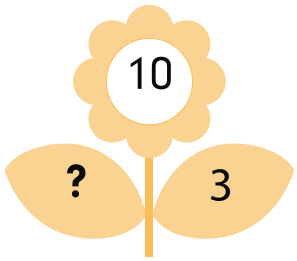

9 10 7 8

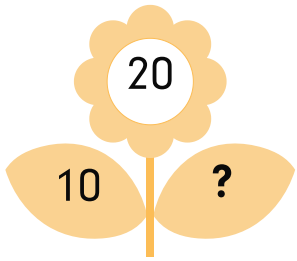

10 11 12 13

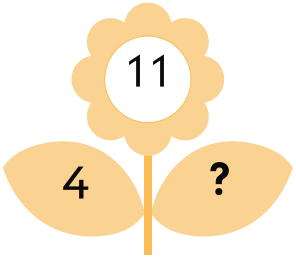

9 10 7 8

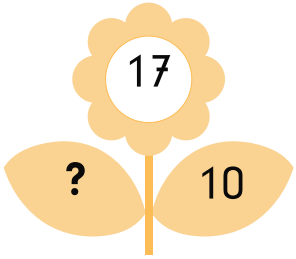

7 8 10 9

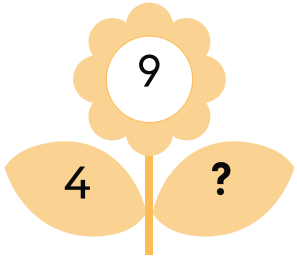

5 6 7 8

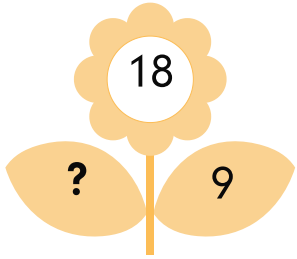

9 10 11 12

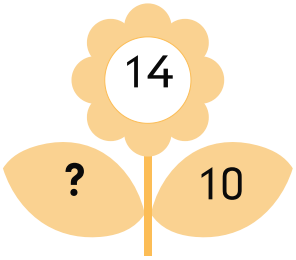

5 7 6 4

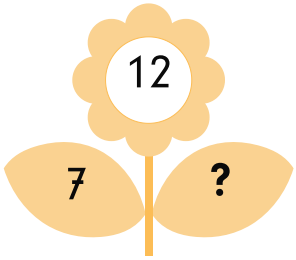

8 5 7 6

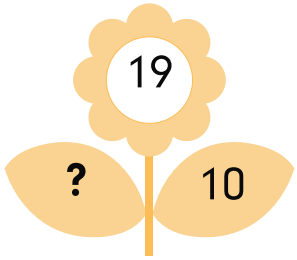

12 11 9 10

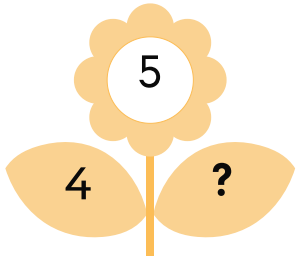

3 1 4 2

Welche Zahl gehört auf das Blatt? | ANTWORTEN

Rechenblumen

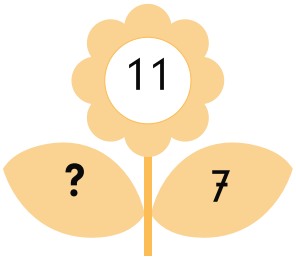

6 **4** 5 7

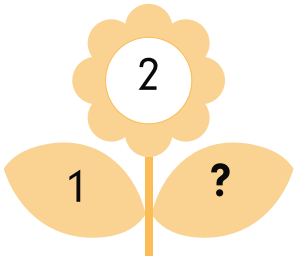

2 **1** 3 4

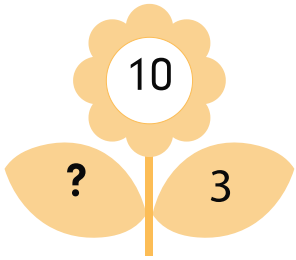

9 10 **7** 8

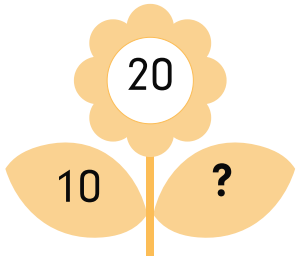

10 11 12 13

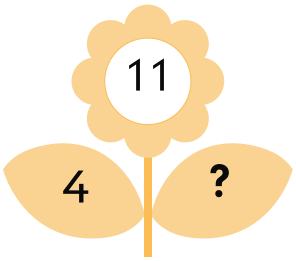

9 10 **7** 8

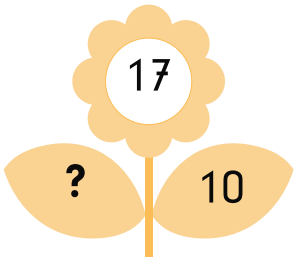

7

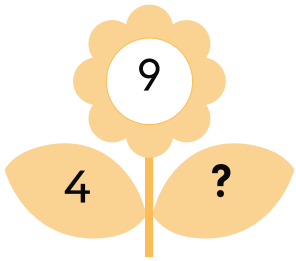

8 10 9

5 6 7 8

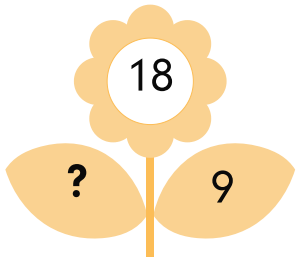

9 10 11 12

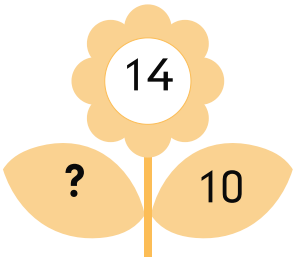

5 7 6 **4**

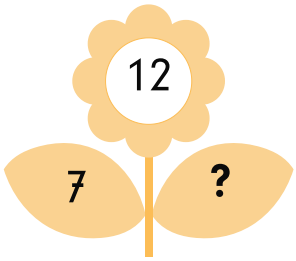

8 **5** 7 6

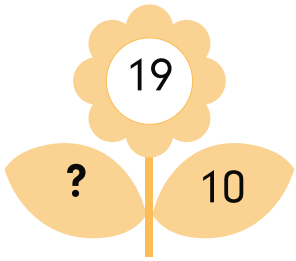

12 11 **9** 10

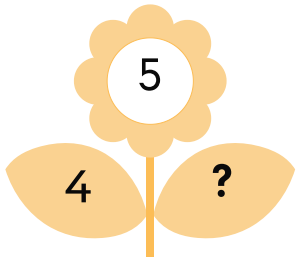

3 **1** 4 2