Wie viele Eier zählst du im Eierkarton?

Mengen

1.

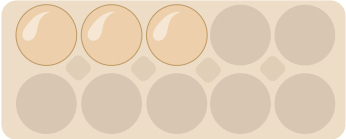

.....

2.

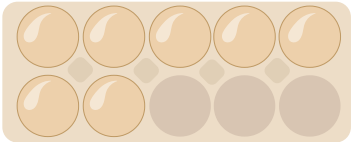

.....

3.

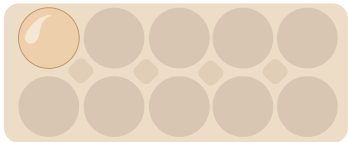

.....

4.

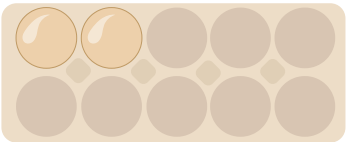

.....

5.

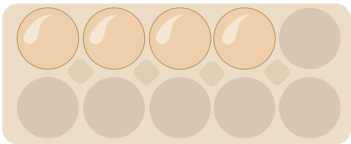

.....

6.

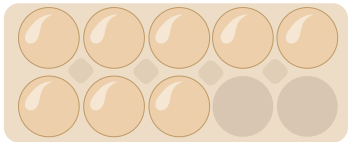

.....

7.

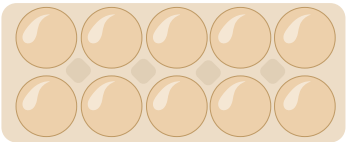

.....

8.

.....

9.

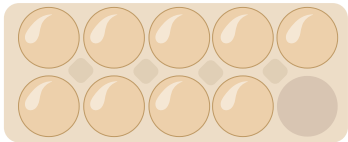

.....

10.

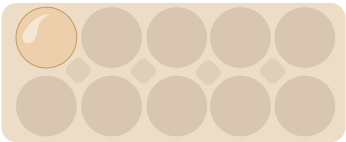

.....

11.

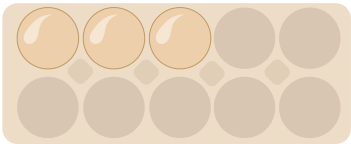

.....

12.

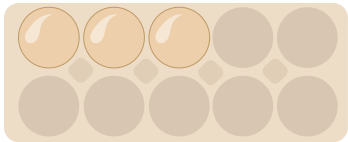

.....

13.

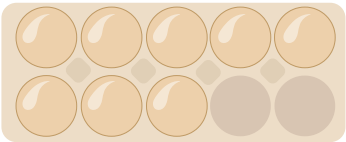

.....

14.

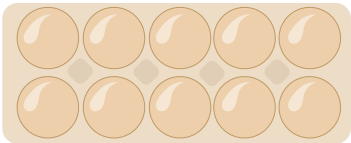

.....

15.

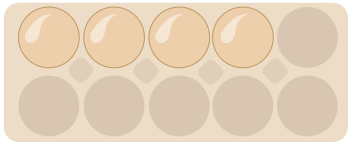

.....

Wie viele Eier zählst du im Eierkarton? | ANTWORTEN

Mengen

1.

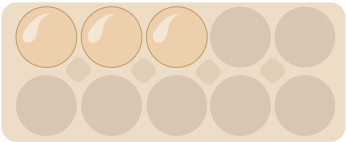

3

2.

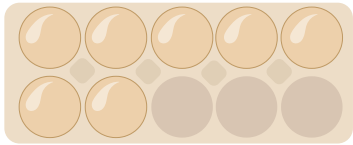

7

3.

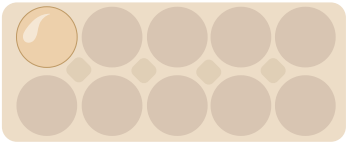

1

4.

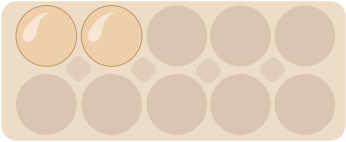

2

5.

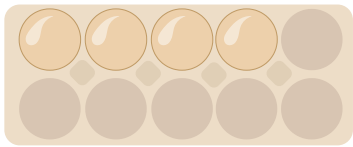

4

6.

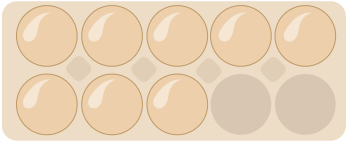

8

7.

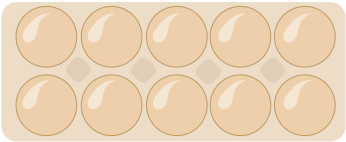

10

8.

0

9.

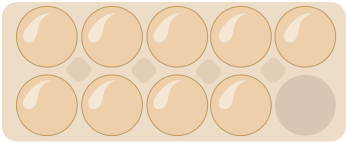

9

10.

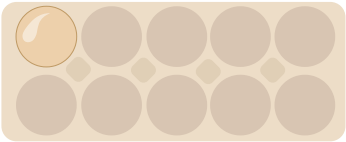

1

11.

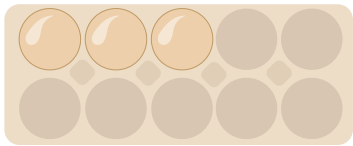

3

12.

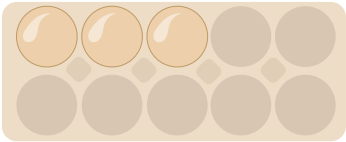

3

13.

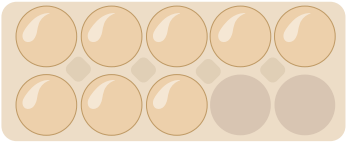

8

14.

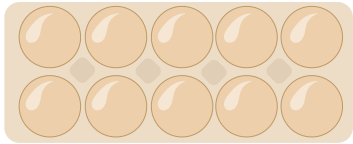

10

15.

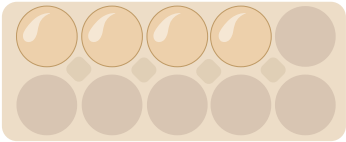

4