Welche Zahl siehst du?

Mengen

1.

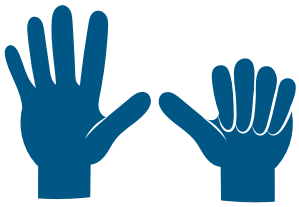

2.

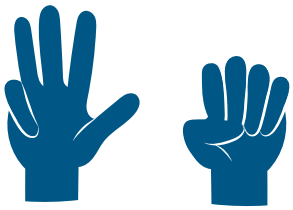

3.

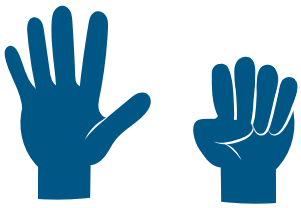

4.

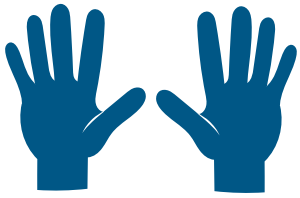

5.

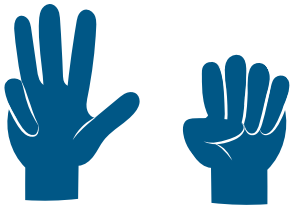

6.

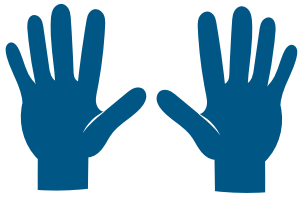

7.

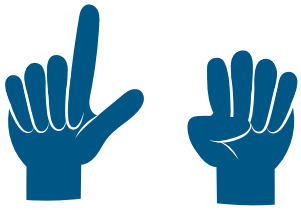

8.

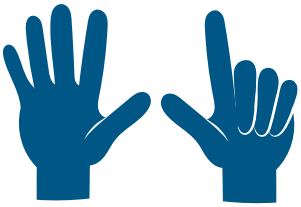

9.

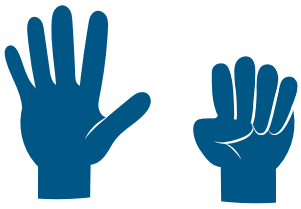

10.

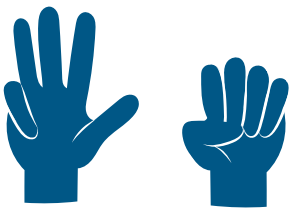

11.

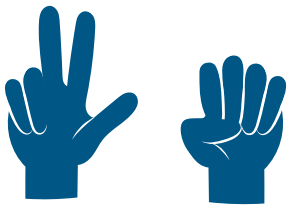

12.

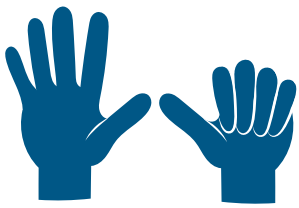

Welche Zahl siehst du? | ANTWORTEN

Mengen

1.

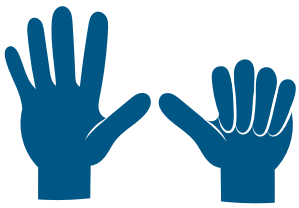

6

2.

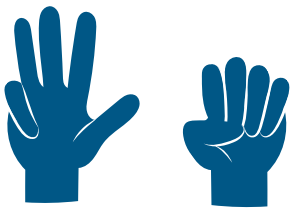

4

3.

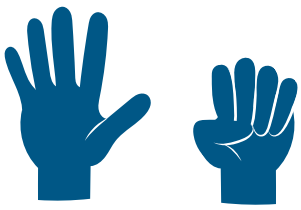

5

4.

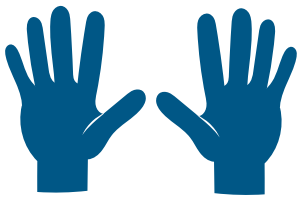

10

5.

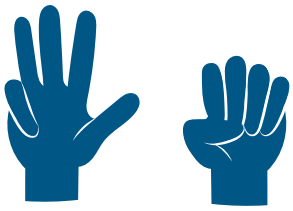

4

6.

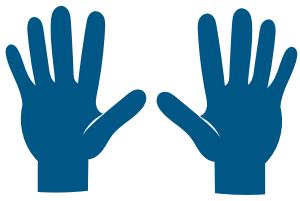

10

7.

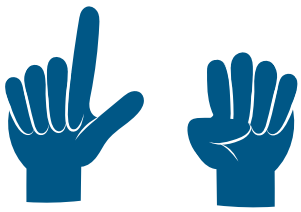

2

8.

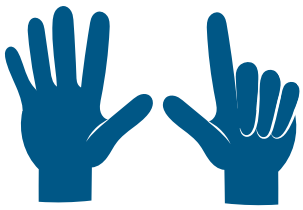

7

9.

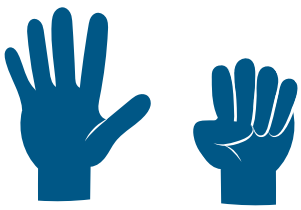

5

10.

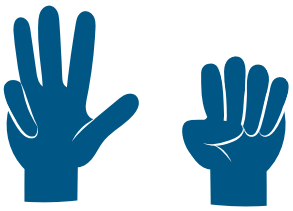

4

11.

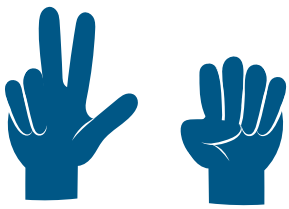

3

12.

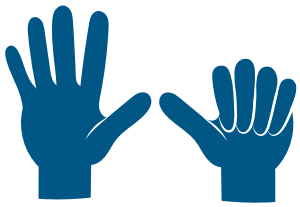

6