Wie viel wurde gewürfelt? (zwei Würfel)

Mengen

1.
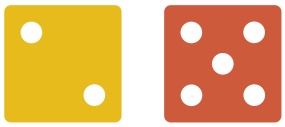

2.
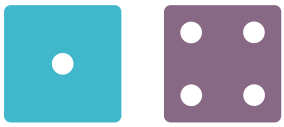

3.
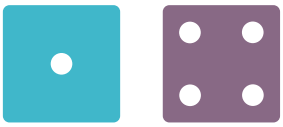

4.
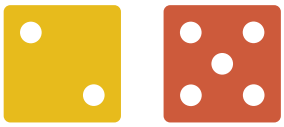

5.
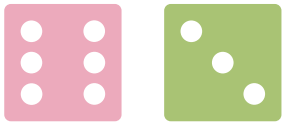

6.
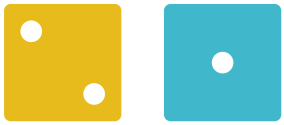

7.
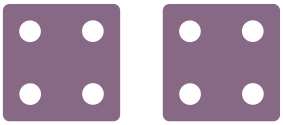

8.
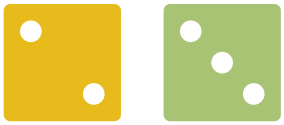

9.
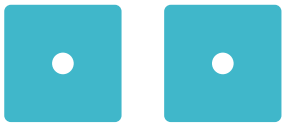

10.
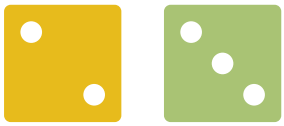

11.
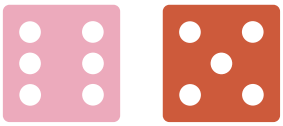

12.
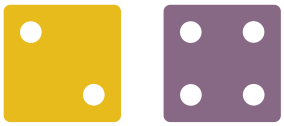

13.
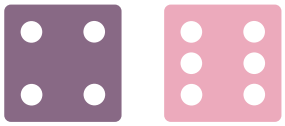

14.
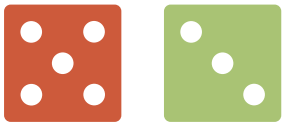

15.
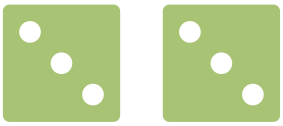

16.
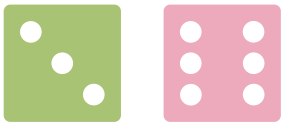

Wie viel wurde gewürfelt? (zwei Würfel) | ANTWORTEN

Mengen

1.

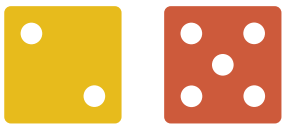

7

2.

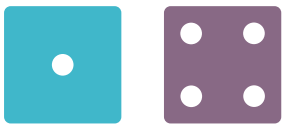

5

3.

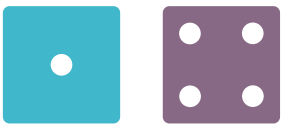

5

4.

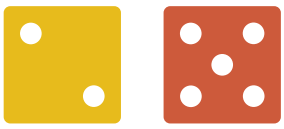

7

5.

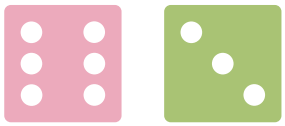

9

6.

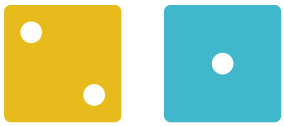

3

7.

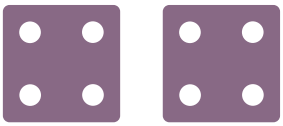

8

8.

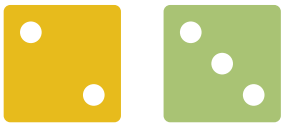

5

9.

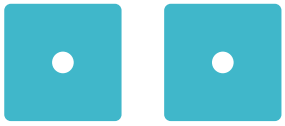

2

10.

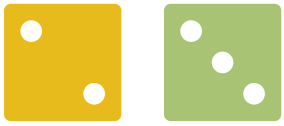

5

11.

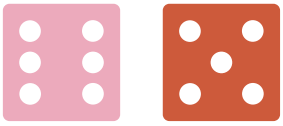

11

12.

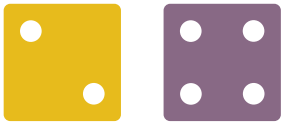

6

13.

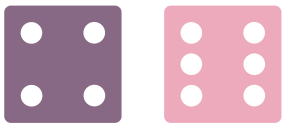

10

14.

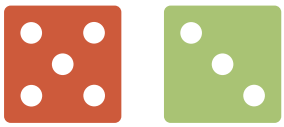

8

15.

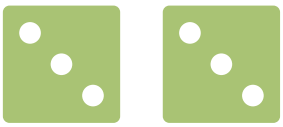

6

16.

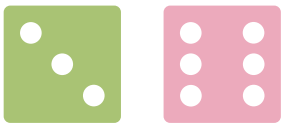

9